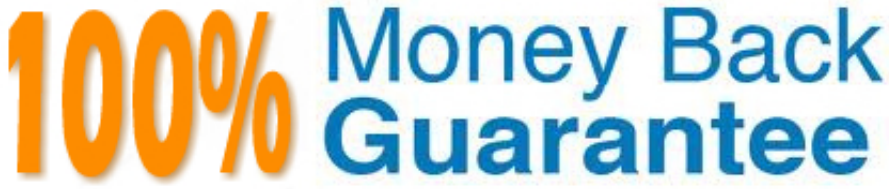

Vendor:EC-COUNCIL

Exam Code:CLAD

Exam Name: Certified LabVIEW Associate Developer Examination

Version: Demo

QUESTION 1

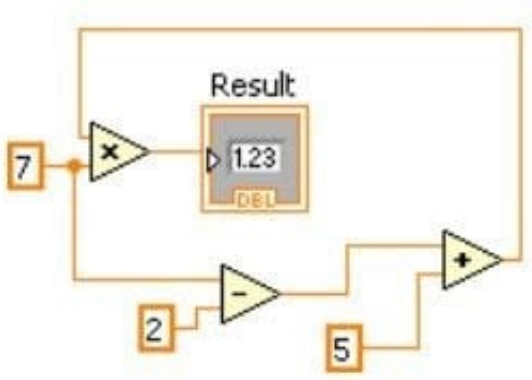

In the figure below, what will Result equal when this calculation is executed?

B. 70

C. 65

D. Indeterminate

Correct Answer: B

QUESTION 2

Which VI memory components are ALWAYS S resident for a SubVI? (Choose all apply)

A. Data Space

B. Front Panel

C. Block Diagram

D. Code

Correct Answer: AD

QUESTION 3

Which of the following cannot be used to transfer data?

A. Local variables

B. Queues

C. Semaphores

D. Notifiers

Correct Answer: C

QUESTION 4

Formula nodes accept which of the following operations?

A. Basic programming language instructions Input and Print

B. Embedding of SubVIs within the Formula Node

C. Pre and post increment (++) and decrement (--) as in the C language

D. The use of nested Formula Node structures

Correct Answer: C

QUESTION 5

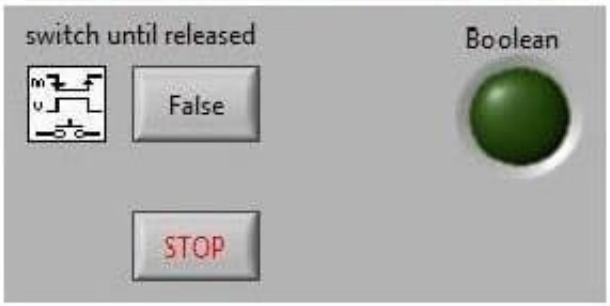

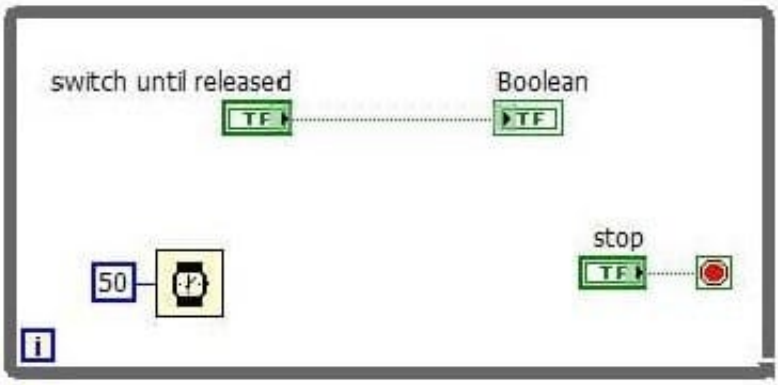

Consider the VI and user actions.

What value will be displayed in the Boolean indicator at 7 seconds and 17 seconds, respectively?

Time in Seconds	User Action
0	Clicks **Run** Arrow
5	Press the **switch until released** button
8	Releases the **switch until released** button
15	Press the **switch until released** button
16	Releases the **switch until released** button
20	Clicks the **stop** button

A. TRUE, TRUE

B. FALSE, TRUE

C. FALSE, FALSE

D. TRUE, FALSE

Correct Answer: A

QUESTION 6

You can use all of the following data types as inputs to the case selector terminal except:

A. Doubles

B. Enumerated type values

C. Strings

D. Integers

Correct Answer: A

QUESTION 7

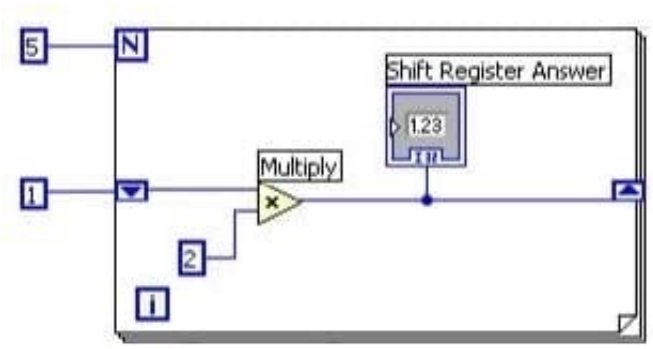

What is the value in Shift Register Answer after the following code has executed?

A. 16

B. 24

C. 32

D. 10

Correct Answer: C

QUESTION 8

Which of the following statements regarding the index of Arrays are NOT true?

A. The index is used to access a particular element of an Array.

B. The index ranges from 1 to n.

C. A 2-D Array has both a column index and a row index.

D. The index ranges from 0 to n-1.

Correct Answer: B

QUESTION 9

The following breakpoint does which of the following:

A. Causes the VI to abort

B. Causes the VI to pause

C. Causes the VI to single step over the addition

D. Causes the VI to single step over the indicator

Correct Answer: B

QUESTION 10

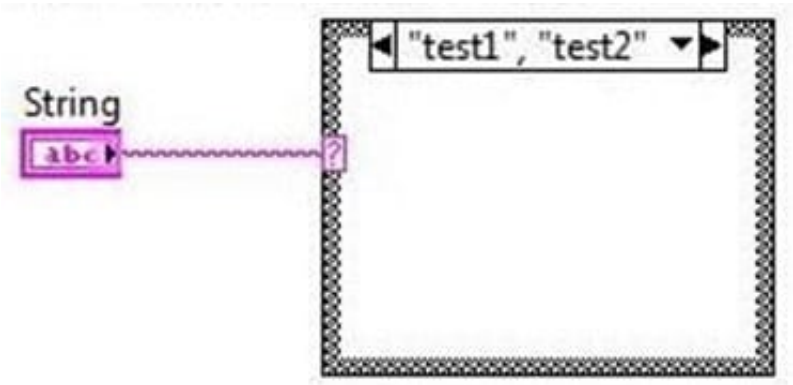

Which of the following scenarios would case this VI to be broken?

A. String has a default value other than "test1" or "test2"

B. Handling more than one value of String in the same case

C. The case structure does not have a Default case

D. The selector tunnel is not wired within the case structure

Correct Answer: C

QUESTION 11

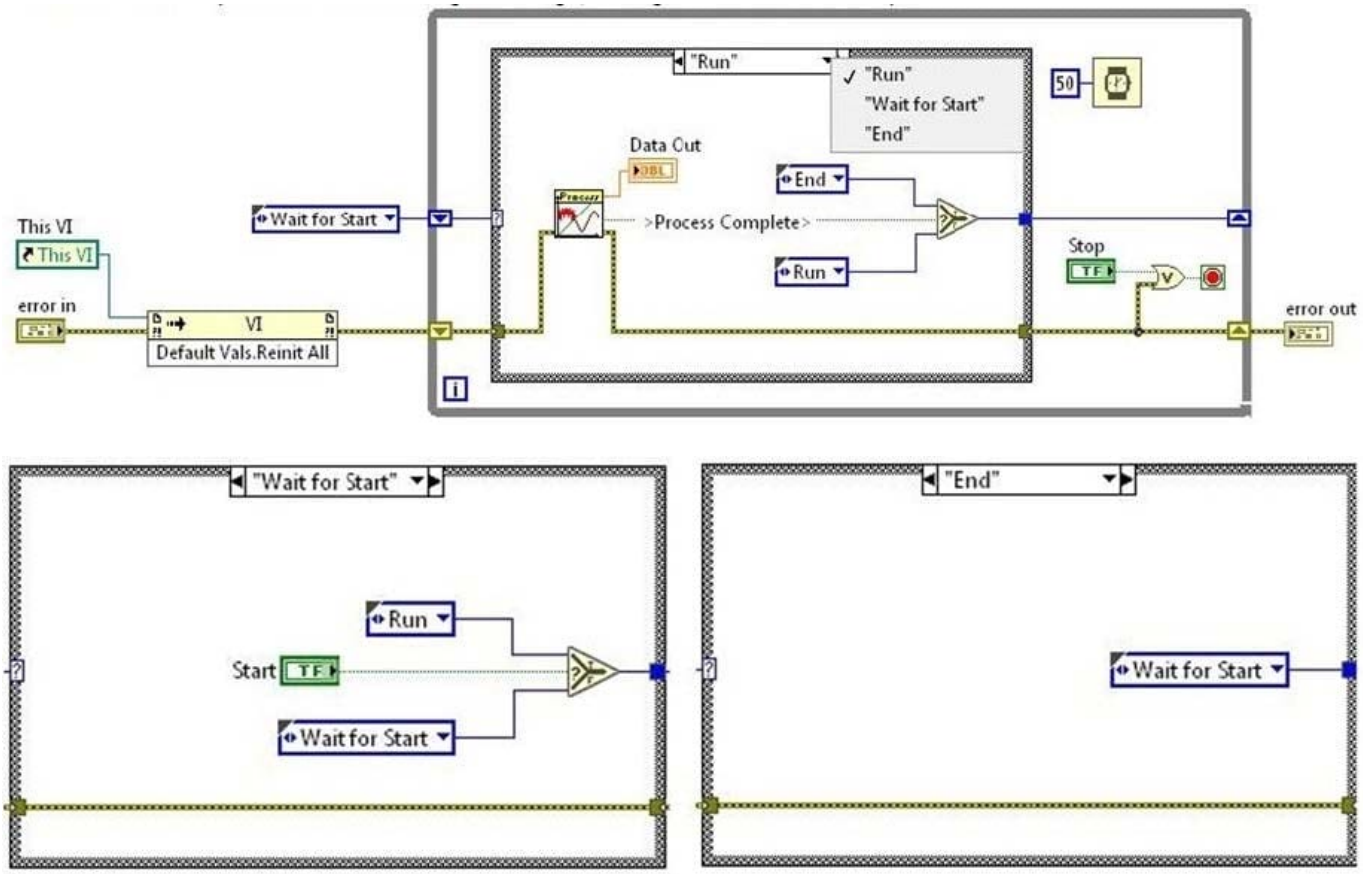

The operator of this VI presses the run arrow, then presses the Start button.

After 3 seconds the Process SubVI sends a "True" value for "Process Complete."

What is the entire sequence of States this VI goes through, starting when the run arrow is pressed?

A. Run, Wait for Start, End, Wait for Start

B. Run, Wait for Start, End

C. Wait for Start, Run, End, Wait for Start

D. Wait for Start, Run, End

Correct Answer: B

QUESTION 12

Which Chart update mode should be used to draw new data from left to right, then clear t he chart and draw new data again from left to right?

A. Strip Chart

B. Scope Chart

C. Sweep Chart

D. Step Chart

Correct Answer: B